ICSE 2024 EXAMINATION

SPECIMEN QUESTION PAPER

CHEMISTRY

(SCIENCE PAPER – 2)

Maximum Marks: 80

Time allowed: Two hours

Answers to this Paper must be written on the paper provided separately.

You will not be allowed to write during first 15 minutes.

This time is to be spent in reading the question paper.

The time given at the head of this Paper is the time allowed for writing the answers.

Section A *is compulsory. Attempt* ***any four*** *questions from* ***Section B****.*

The intended marks for questions or parts of questions are given in brackets [ ].

SECTION A

(Attempt ***all*** *questions from this Section.)*

Question 1

Choose the correct answers to the questions from the given options. [15]

(Do not copy the question, write the correct answers only.)

(i) An aqueous solution of copper sulphate turns colourless on electrolysis.

Which of the following could be the electrodes?

P. anode: copper; cathode: copper

Q. anode: platinum; cathode: copper

R. anode: copper; cathode: platinum

(a) only P

(b) only Q

(c) only R

(d) both Q and R

(ii) A compound P is heated in a test tube with sodium hydroxide solution. A red litmus paper held at the mouth of the test tube turns blue.

Which of the following could compound P be?

(a) zinc sulphate

(b) copper sulphate

(c) ferrous sulphate

(d) ammonium sulphate

(iii) The atomic masses of sulphur (S), oxygen (O), and helium (He) are approximately 32, 16, and 4 respectively.

Which of the following statements regarding the number of atoms in 32 g of sulphur, 16 g of oxygen, and 4 g of helium is correct?

P. 16 g of oxygen contains four times the number of atoms as 4 g of helium.

Q. 16 g of oxygen contains half the number of atoms as 32 g of sulphur.

(a) only P

(b) only Q

(c) both P and Q

(d) neither P nor Q

(iv) Ammonia gas is passed through quicklime and then collected in a jar. Red and blue litmus papers are placed in the jar. W, X, Y and Z are the four observations.

Which of the above observations correctly shows the reaction of the litmus papers to ammonia?

	Red litmus paper	**Blue litmus paper**
W	turns blue	remains blue
X	remains red	remains blue
Y	remains red	turns red
Z	turns blue	turns red

(a) W

(b) X

(c) Y

(d) Z

(v) Glucose reacts with concentrated sulphuric acid to give a very pure form of carbon called sugar charcoal.

The reaction taking place is:

(a) oxidation

(b) combustion

(c) dehydration

(d) combination

(vi)

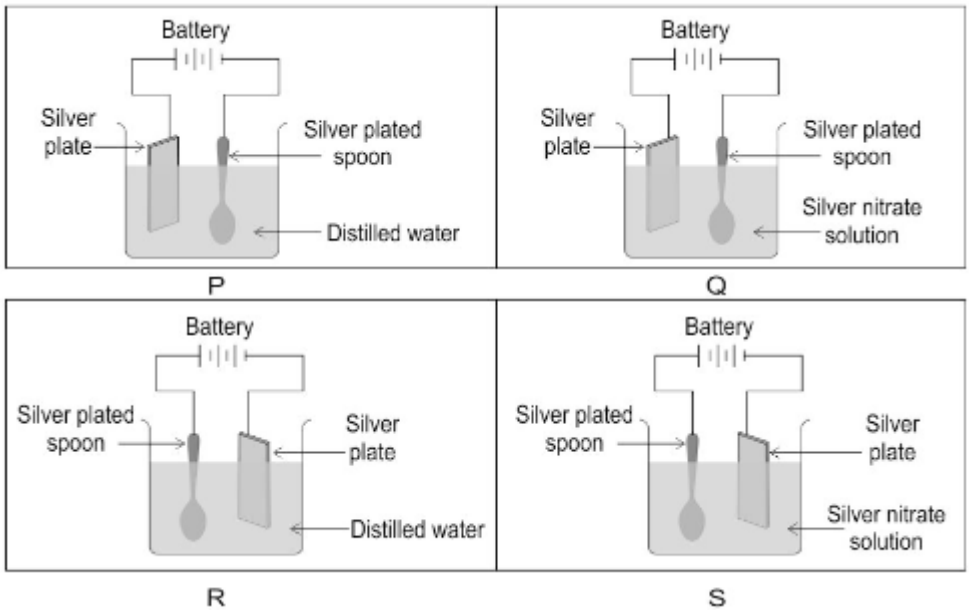

In which of the following electrolytic cells [P, Q, R or S] will silver plating be done on the spoon?

(a) P

(b) Q

(c) R

(d) S

(vii) The basicity of acetic acid is:

(a) 1

(b) 2

(c) 3

(d) 4

(viii) $A \rightarrow A^{+3}$; $B \rightarrow B^{-1}$

Number of electrons present in the outermost shell of atoms A and B respectively are:

(a) 5, 1

(b) 3, 1

(c) 3, 7

(d) 5, 7

(ix) A _____ solution is observed after placing Magnesium metal in a solution of Copper sulphate for half an hour.

(a) Blue

(b) Colourless

(c) Reddish brown

(d) Dirty green

(x) An element with atomic no. _____ will form an acidic oxide.

(a) 3

(b) 17

(c) 11

(d) 13

(xi) Which of the following is NOT true with respect to nitric acid?

(a) It is a strong reducing agent

(b) It is a strong oxidizing agent

(c) It is unstable to heat

(d) It liberates sulphur dioxide gas when treated with potassium sulphite

(xii) _____ is the functional group in methanol.

(a) >C=O

(b) –OH

(c) –CHO

(d) –COOH

(xiii) The process of electrolysis is an example of:

(a) Oxidation reaction

(b) Reduction reaction

(c) Redox reaction

(d) Displacement reaction

(xiv) The catalyst used in Ostwald's process is _____.

(a) Finely divided iron

(b) Graphite

(c) Vanadium pentoxide

(d) Platinum

(xv) An element belongs to third period and sixteenth group. It will have _____ electrons in its valence shell.

(a) 2

(b) 5

(c) 6

(d) 3

Question 2

(i)

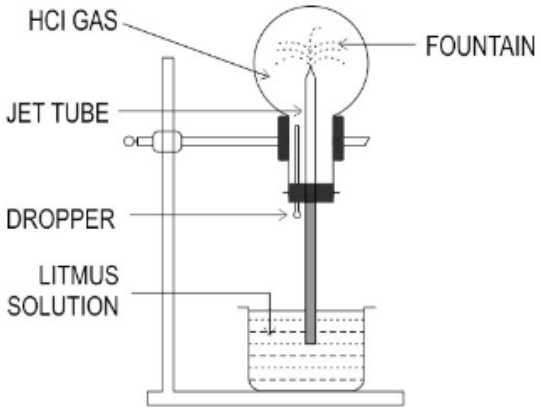

The setup shown below is that of the fountain experiment with hydrogen chloride gas in the flask. [5]

The fountain starts when a few drops of water from the dropper are introduced into the flask. Instead of the drops of water, Pooja started the fountain by introducing a few drops of Sodium hydroxide into the flask.

(a) Explain why the litmus solution gets sucked up when Sodium hydroxide is used.

(b) What will be the colour of the fountain when Sodium hydroxide is used? Justify your answer.

(c) If instead of HCl gas, ammonia gas is filled in the flask and water is introduced from the dropper, will there be a different observation? Justify your answer.

(ii) Match the following Column A with Column B. [5]

	Column A		Column B
(a)	Aluminium	1.	Covalent compound
(b)	Sulphuric acid	2.	Carbonate ore
(c)	Calcination	3.	Hall Heroult's process
(d)	Calcium Chloride	4.	Contact Process
(e)	Carbon tetrachloride	5.	Electrovalent compound

(iii) Complete the following by choosing the correct answers from the bracket: [5]

(a) If an element has one electron in the outermost shell then it is likely to have the _____ [smallest/ largest] atomic size amongst all the elements in the same period.

(b) _____ [sulphuric acid/ hydrochloric acid] does not form an acid salt.

(c) A _____ [reddish brown/ dirty green] coloured precipitate is formed when ammonium hydroxide is added to a solution of ferric chloride.

(d) Alkanes undergo _____ [addition/ substitution] reactions.

(e) An _____ [alkaline/acidic] solution will turn methyl orange solution pink.

(iv) Identify the following: [5]

(a) A bond formed between two atoms by sharing of a pair of electrons, with both electrons being provided by the same atom.

(b) A salt formed by the complete neutralization of an acid by a base.

(c) A reaction in which the hydrogen of an alkane is replaced by a halogen.

(d) The energy required to remove an electron from a neutral gaseous atom.

(e) A homogenous mixture of two or more metals or a metal and a non-metal in a definite proportion in their molten state.

(v) (a) Draw the structural diagram for the following compounds: [5]

1. 1- propanal
2. 1, 2 dichloro ethane
3. But-2-ene

(b) Give the IUPAC name of the following organic compounds:

1.

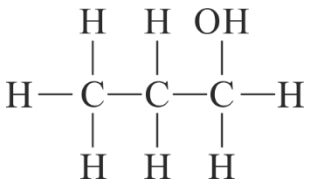

2.

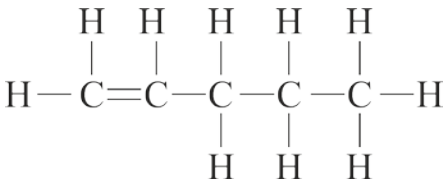

SECTION B

*(Attempt **any four** questions.)*

Question 3

(i) Identify the reactant and write the balanced equation for the following: [2]

Nitric acid reacts with compound Q to give a salt $Ca(NO_3)_2$, water and carbon dioxide.

(ii) What property of Sulphuric acid is exhibited in each of the following cases: [2]

(a) In the preparation of HCl gas when it reacts with Sodium chloride.

(b) When conc. Sulphuric acid reacts with Copper to produce Sulphur dioxide gas.

(iii) The electron affinity of an element X is greater than that of element Y. [3]

(a) How is the oxidising power of X likely to compare with that of Y?

(b) How is the electronegativity of X likely to compare with that of Y?

(c) State whether X is likely to be placed to the left or to the right of Y in the periodic table?

(iv) (a) State wether the following statements are TRUE or FALSE. Justify your answer. [3]

1. In an electrovalent compound, the cation attains the electronic configuration of the noble gas that comes after it in the periodic table.
2. In the formation of a compound PQ_2, atom P gives one electron to each atom of Q. The compound PQ_2 is a good conductor of electricity.

(b) Calculate the number of moles in 22 grams of carbon dioxide .

Question 4

(i) The following questions relate to the extraction of Aluminium by electrolysis. [2]

(a) Name the other aluminum containing compound added to alumina.

(b) Give a balanced equation for the reaction that takes place at the cathode.

(ii) A gas cylinder of capacity 40 dm^3 is filled with gas X the mass of which is 20 g. When the same cylinder is filled with hydrogen gas at the same temperature and pressure the mass of hydrogen is 2 g. Find the relative molecular mass of the gas. [2]

(iii) Give balanced equations for each of the following: [3]

(a) Action of warm water on Aluminium nitride.

(b) Oxidation of carbon with conc. Nitric acid.

(c) Dehydration of ethanol by conc. Sulphuric acid at a temperature of 170^oC.

(iv) With respect to Haber's process answer the following: [3]

(a) Temperature of the reaction

(b) Catalyst used

(c) Balanced equation for the reaction occurring

Question 5

(i) (a) Ranjana wants to prove that ammonia is a reducing agent. To demonstrate this, she passes ammonia gas over heated copper oxide. What will she observe? [2]

(b) Write a balanced chemical equation for the above reaction.

(ii) Name the alloy which is made up of: [2]

(a) Copper, Zinc and Tin

(b) Lead and Tin

(iii) Seema takes a blue crystalline salt P in a test tube. On heating it produces a white anhydrous powder. P is dissolved in water. Zinc is added to one part of the solution and to another part of the solution Barium chloride is added. [3]

(a) Name the compound P.

(b) Mention one observation when zinc is added to the solution of P.

(c) State the colour of the precipitate formed when barium chloride is added to the solution of P.

(iv) Give reasons: [3]

(a) Ethene undergoes addition reaction.

(b) Hydrocarbons can be used as fuels.

(c) Hydrogen chloride gas cannot be collected over water.

Question 6

(i) Name the following: [2]

(a) The ore of Zinc containing its sulphide .

(b) The most commonly used oxide ore of Aluminium.

(ii) State one observation in the following cases: [2]

(a) Sodium chloride solution is added to a solution of lead nitrate.

(b) Barium chloride solution is added to a solution of Zinc sulphate.

(iii) Copper sulphate solution is electrolysed using copper electrodes. [3]

(a) Which electrode [cathode or anode] is the oxidizing electrode? Why?

(b) Write the equation for the reaction occurring at the above electrode.

(iv) X [2, 8, 7] and Y [2, 8, 2] are two elements. Using this information complete the following: [3]

(a) _____ is the metallic element.

(b) Metal atoms tend to have a maximum of _____ electrons in the outermost shell.

(c) _____ is the reducing agent.

Question 7

(i) The empirical formula of an organic compound is C_3H_4N. Its molecular weight is 108. Find the amount of carbon in one mole of the compound. Show all the steps involved. (Atomic weights: C- 12; H- 1; N- 14) [3]

(ii) (a) Mahesh prepared a basic solution X that has a pH 7. [3]
How will the pH of the solution X change on addition of the following:

1. Hydrochloric acid
2. a solution of a base

(b) The atomic number of an element is 15. To which group will this element belong to?

(iii) 8.2 grams of calcium nitrate is decomposed by heating according to the equation [4]

$2Ca(NO_3)_2$ _____ → $2CaO + 4NO_2 + O_2$

Calculate the following:

(a) Volume of nitrogen dioxide obtained at STP

(b) Mass of CaO formed

[Atomic weights: Ca –40 , N—14, O—16]

Question 8

(i) State giving reasons if: [2]

(a) zinc and aluminium can be distinguished by heating the metal powder with concentrated sodium hydroxide solution.

(b) calcium nitrate and lead nitrate can be distinguished by adding ammonium hydroxide solution to the salt solution.

(ii) Draw the electron dot diagram of Hydronium ion. [2]

(iii) Give balanced equations for the following: [3]

(a) Laboratory preparation of ethyne from calcium carbide.

(b) Conversion of acetic acid to ethyl acetate.

(c) Laboratory preparation of nitric acid.

(iv) Identify the following substances: [3]

(a) An alkaline gas which produces dense white fumes when reacted with HCl gas.

(b) The anion present in the salt, which produces a gas with the smell of rotten eggs when reacted with dil. HCl.

(c) The particles present in strong electrolytes.